Name: _____ Date: _____

What Time is it?

Write the times shown on the clocks.

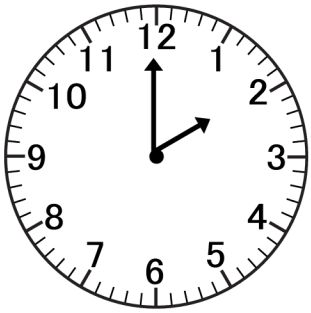

1. _____

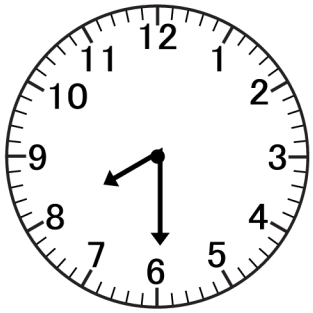

2. _____

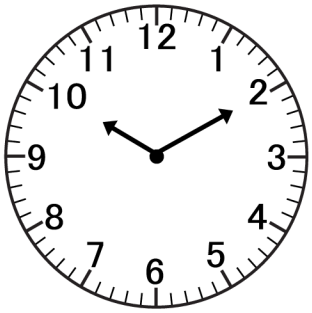

3. _____

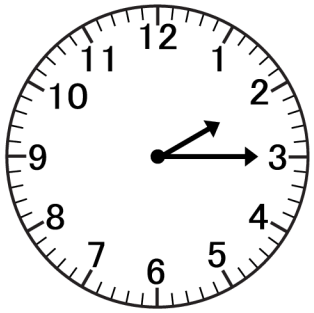

4. _____

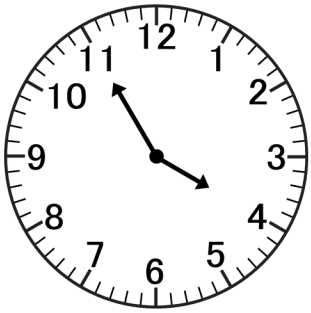

5. _____

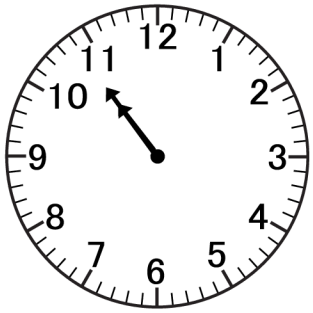

6. _____

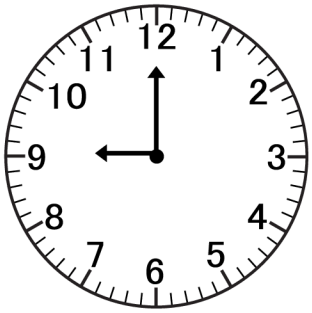

7. _____

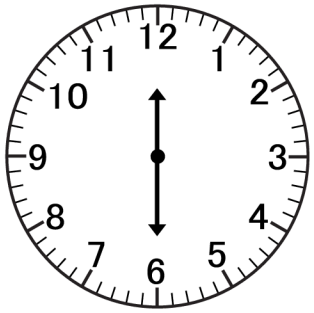

8. _____

Draw hands on the clocks to show the times.

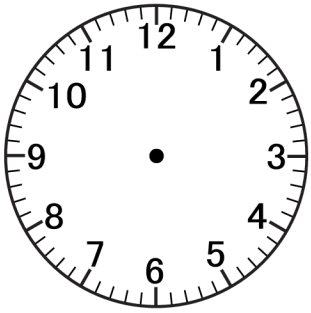

9. 9:25

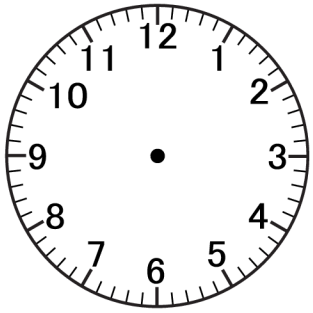

10. 6:30

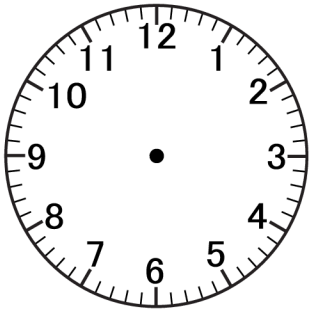

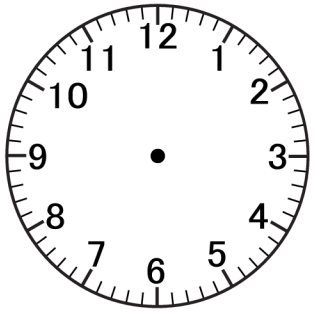

11. 12:05

12. 4:35